EXERCICE 2C.1

Compléter ces patrons de cylindres (Périmètre d'un cercle est donné par la formule « $2\pi R$ ») :

a.

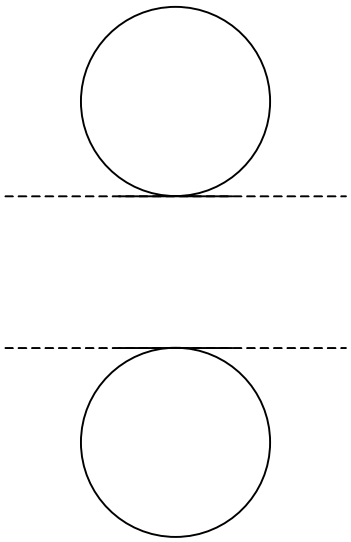

b.

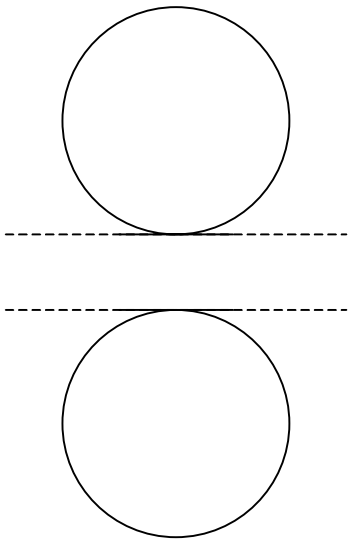

c.

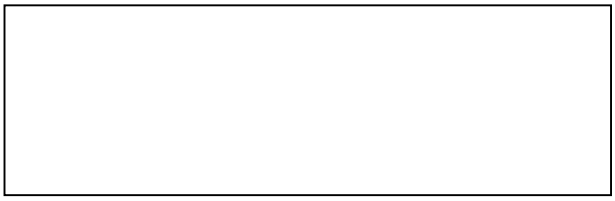

d.

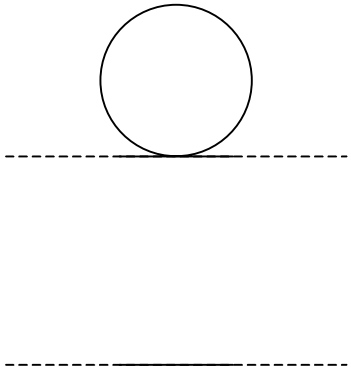

EXERCICE 2C.2

a.

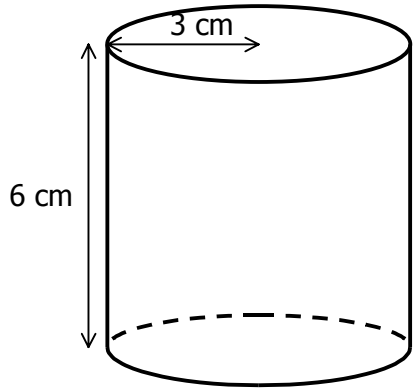

Construire le patron de ce cylindre de révolution :

b.

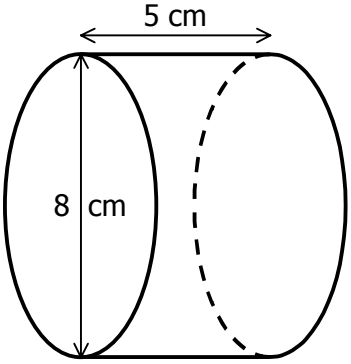

Construire le patron de ce cylindre de révolution :

c.

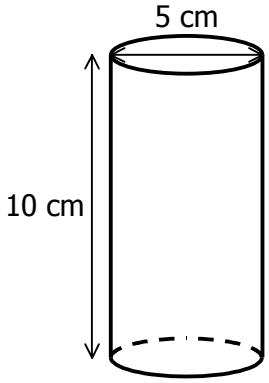

Construire le patron de ce cylindre de révolution :